Strength of Mechanical Constructions
Castigliano's Theorem – examples

The beams shown below have the cross-section A, second moment I and are made of material characterised by the Young modulus E. Parameter of length l as well as the load q are known. For particular beam:

a)

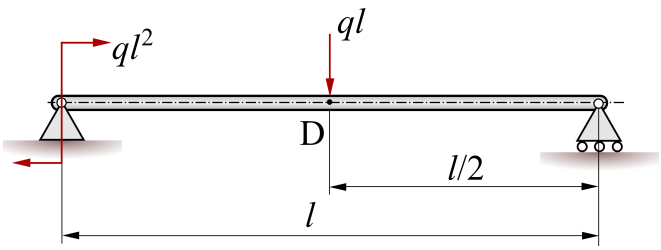

determine the vertical displacement at point D

b)

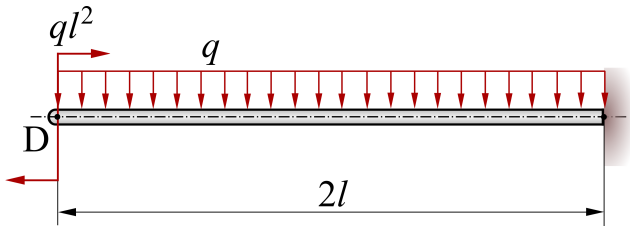

determine the slope (angle of rotation) at point D

c)

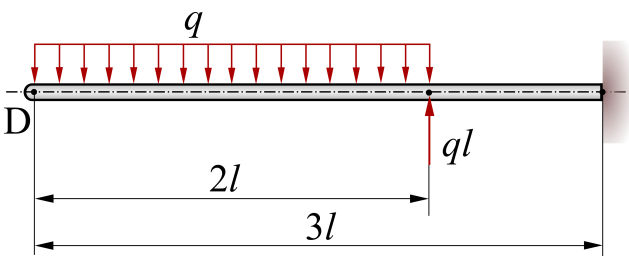

determine the vertical displacement and the slope at point D

d)

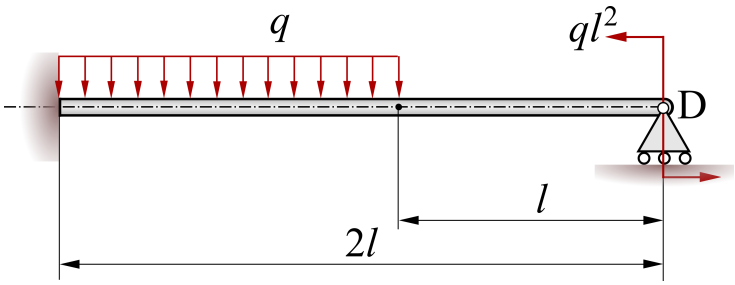

determine the reaction at point D